Gabriela Koperschmidt, Reinekestrasse 22, 27472 Cuxhaven, ☎ 04721/39021

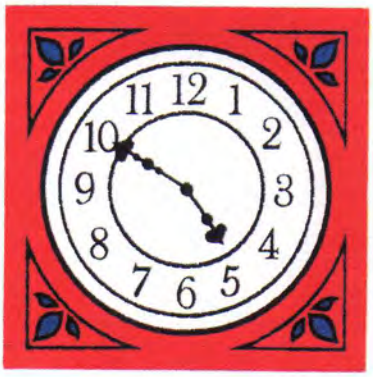

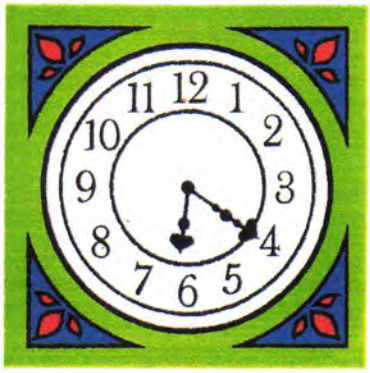

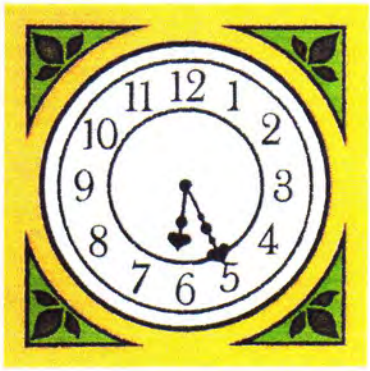

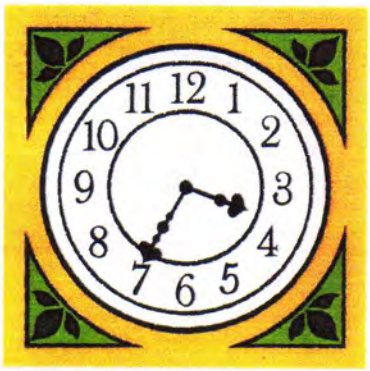

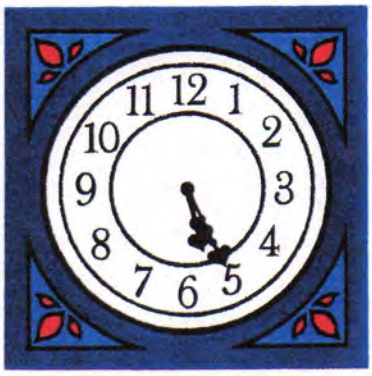

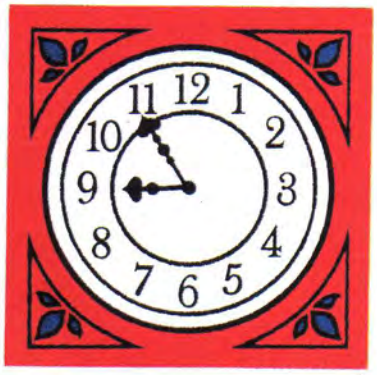

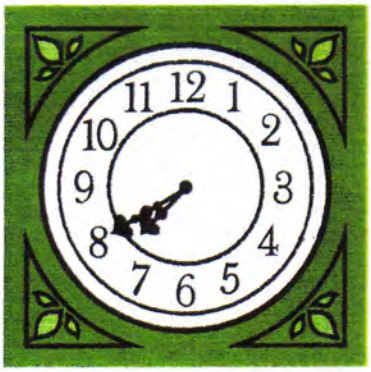

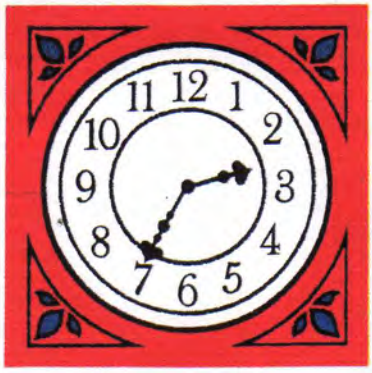

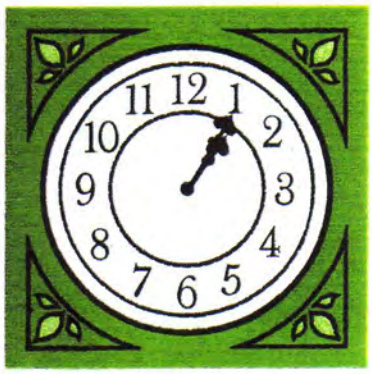

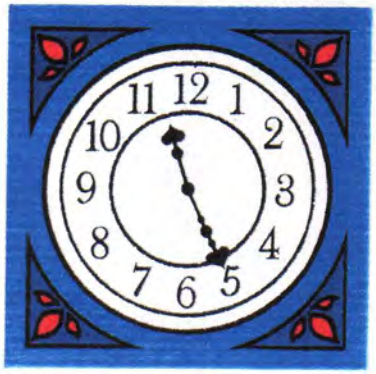

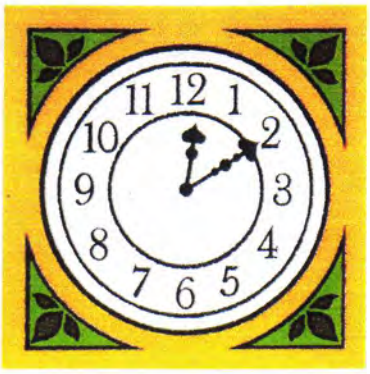

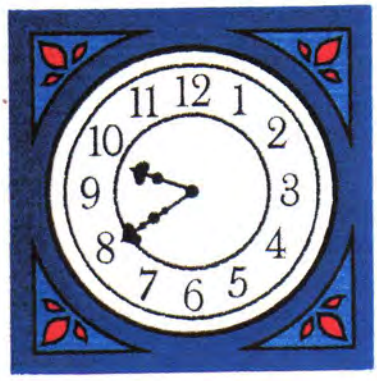

Welche Zeit zeigt die Uhr jeweils?

Gabriela Koperschmidt, Reinekestrasse 22, 27472 Cuxhaven,☎ 04721/39021

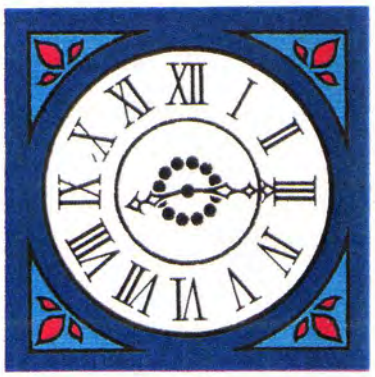

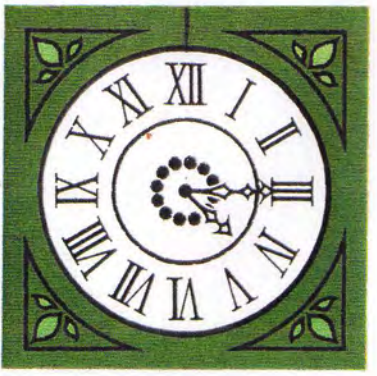

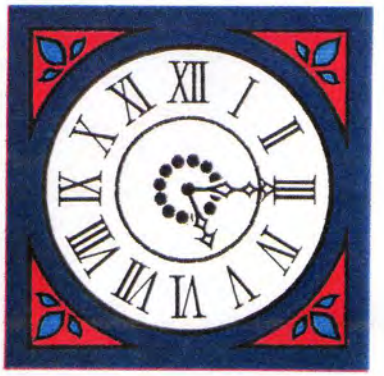

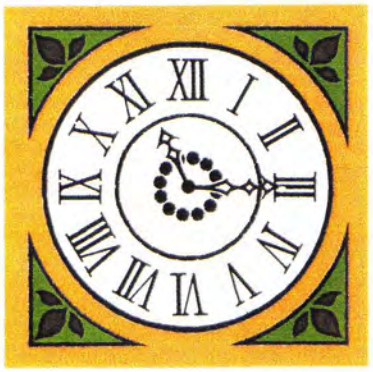

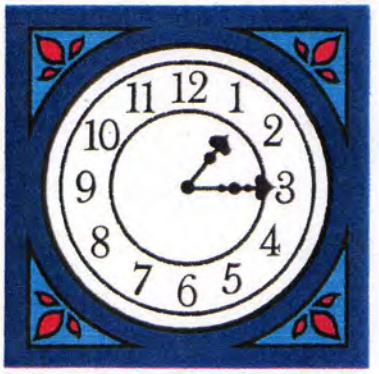

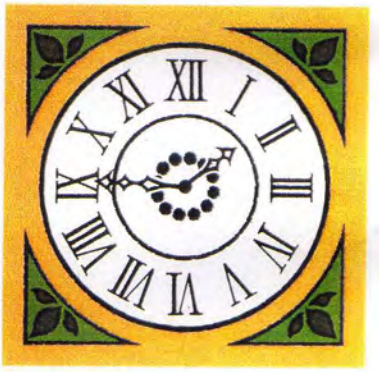

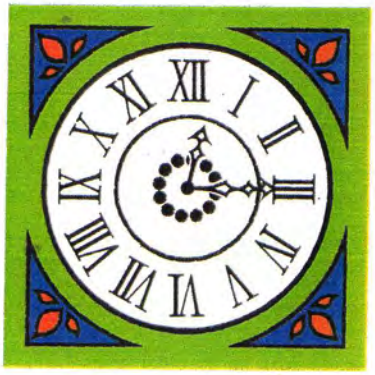

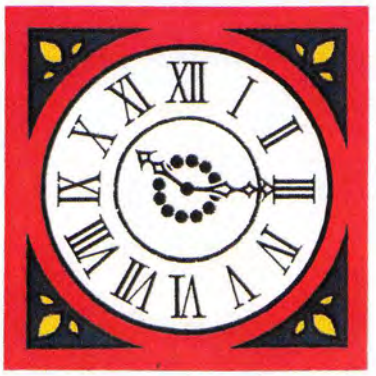

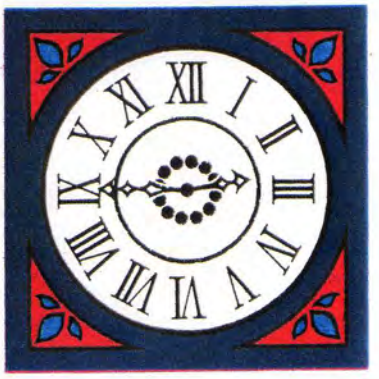

Welche Zeit zeigt die Uhr jeweils?

Gabriela Koperschmidt, Reinekestrasse 22, 27472 Cuxhaven,☎ 04721/39021

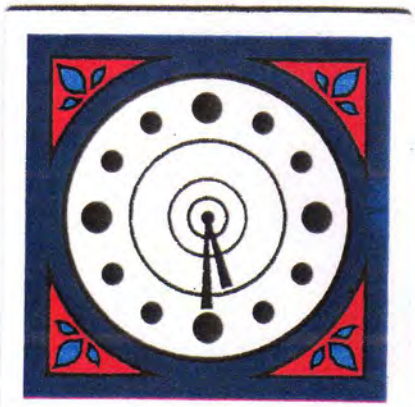

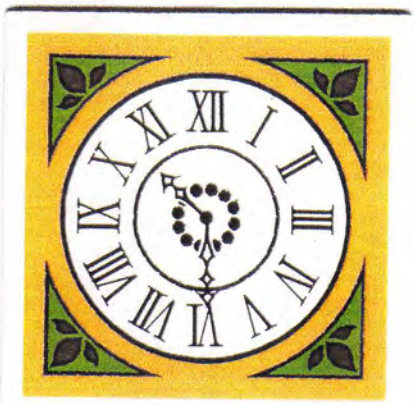

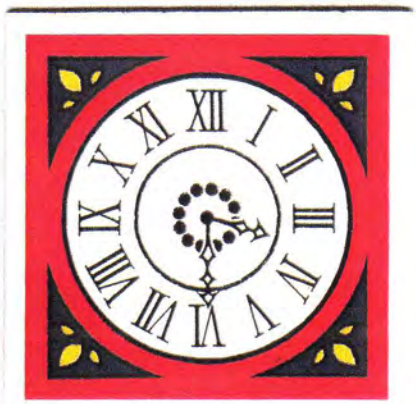

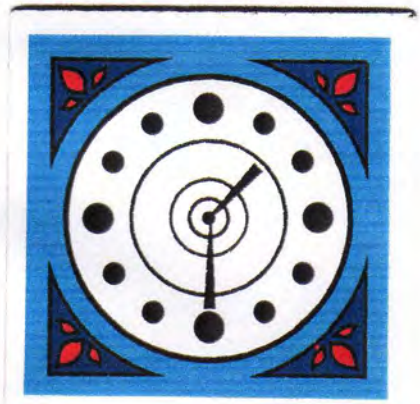

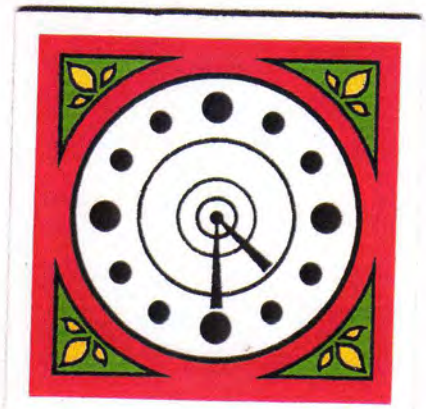

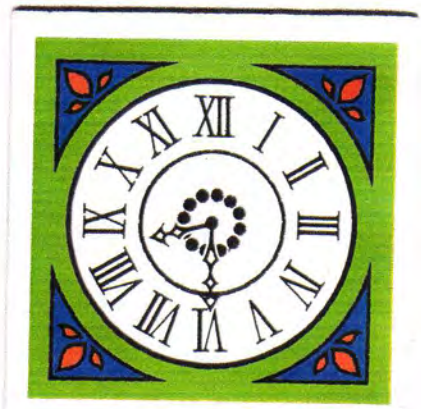

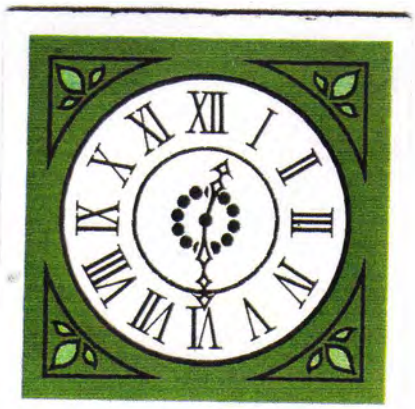

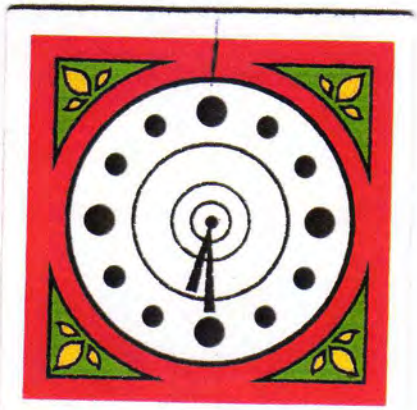

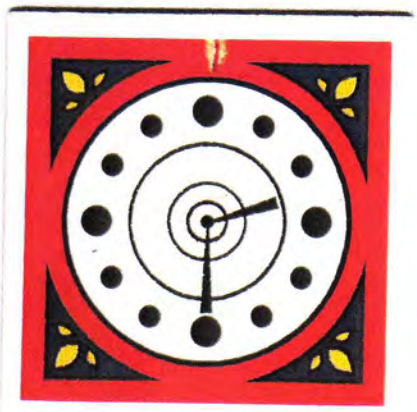

Welche Zeit zeigt die Uhr jeweils?

Gabriela Koperschmidt, Reinekestrasse 22, 27472 Cuxhaven, ☎ 04721/39021

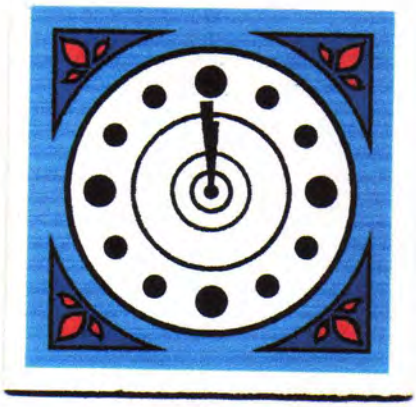

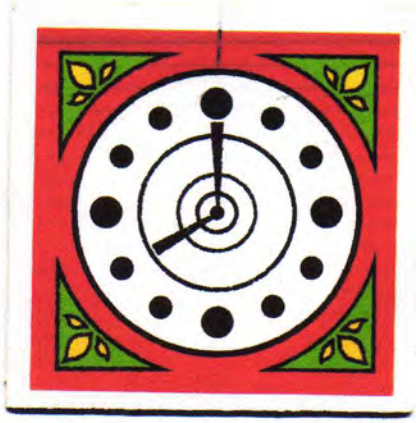

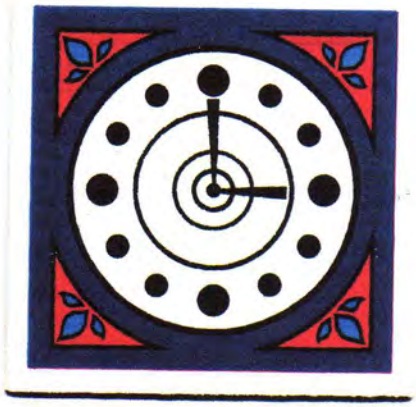

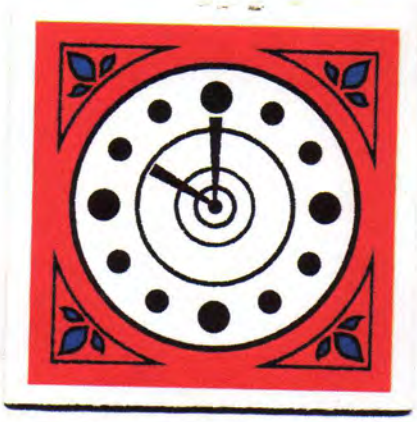

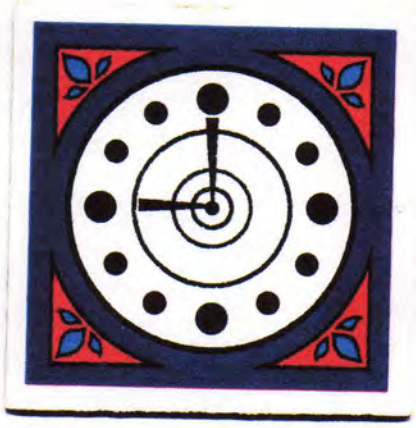

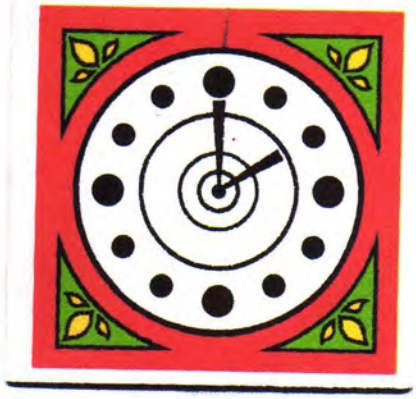

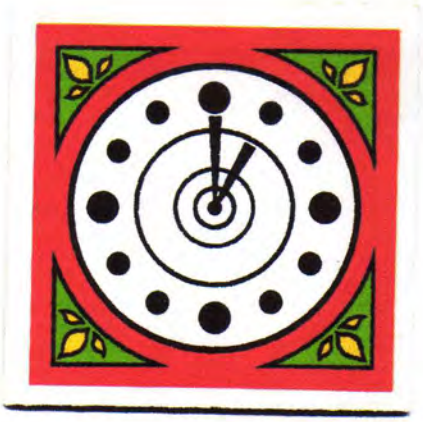

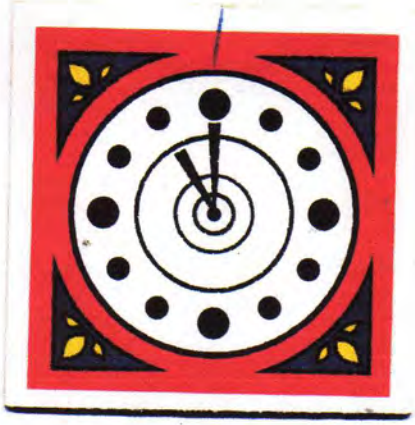

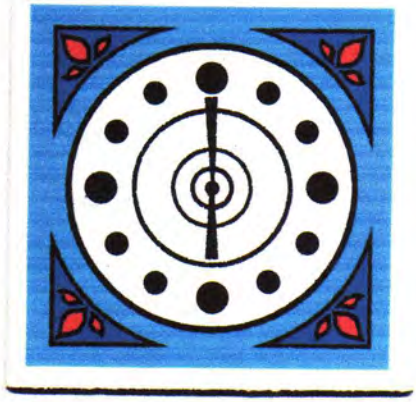

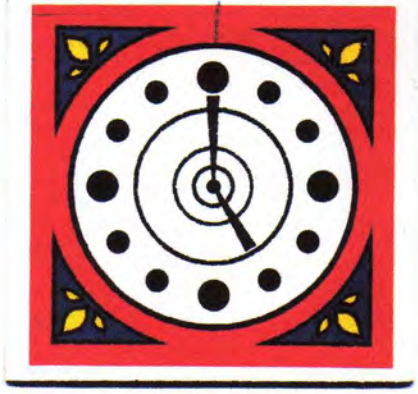

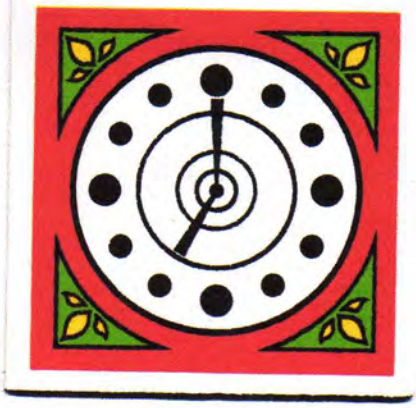

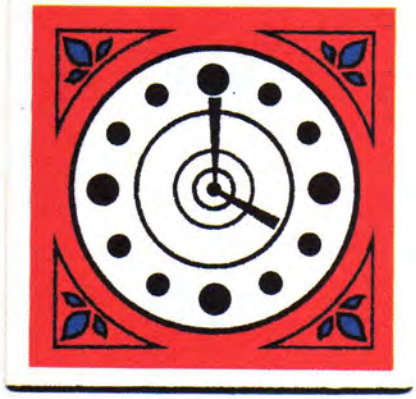

Welche Zeit zeigt die Uhr jeweils?

Gabriela Koperschmidt, Reinekestrasse 22, 27472 Cuxhaven, ☎ 04721/39021

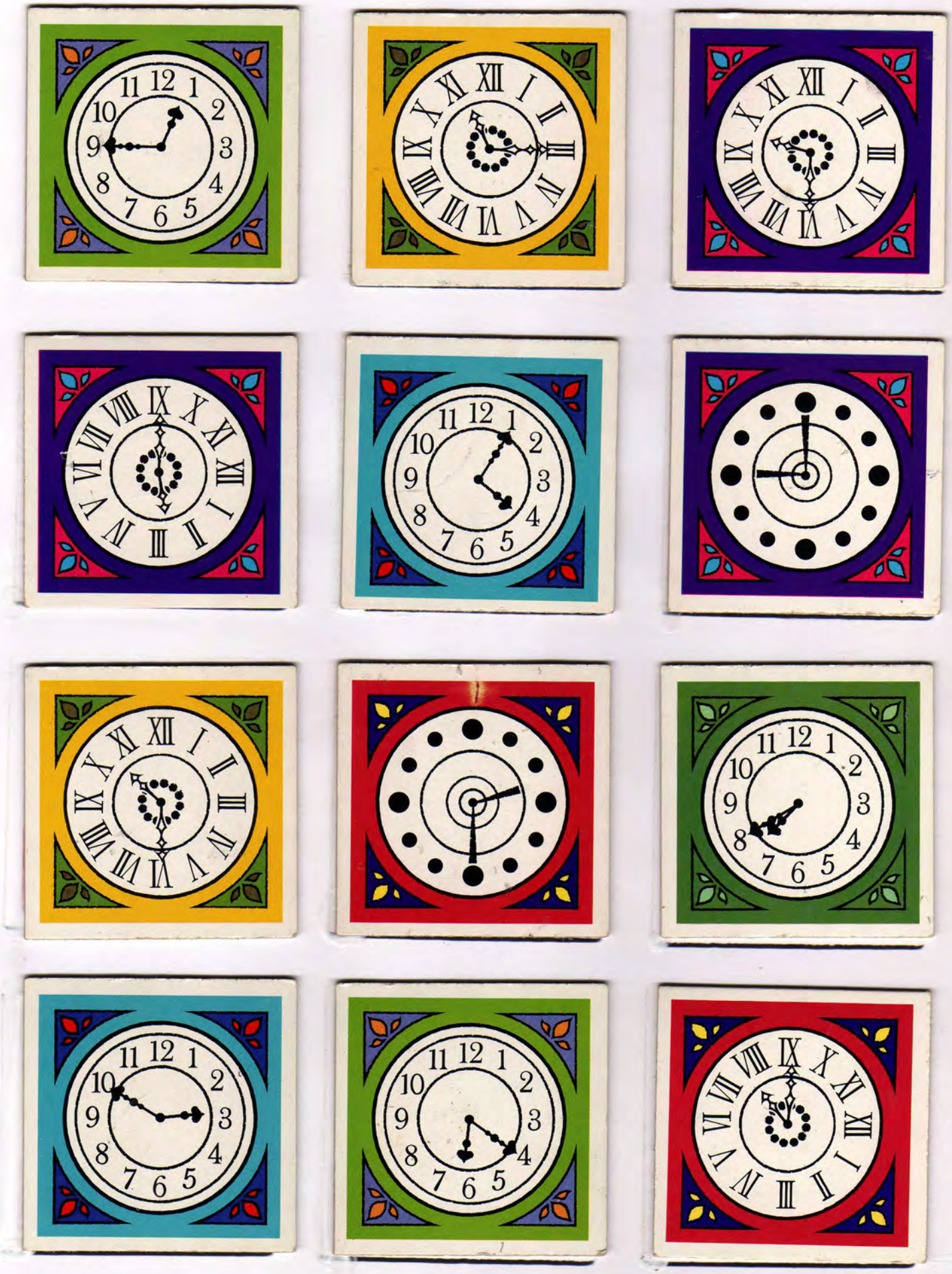

Welche Zeit zeigt die Uhr jeweils?

Gabriela Koperschmidt, Reinekestrasse 22, 27472 Cuxhaven, ☎ 04721/39021

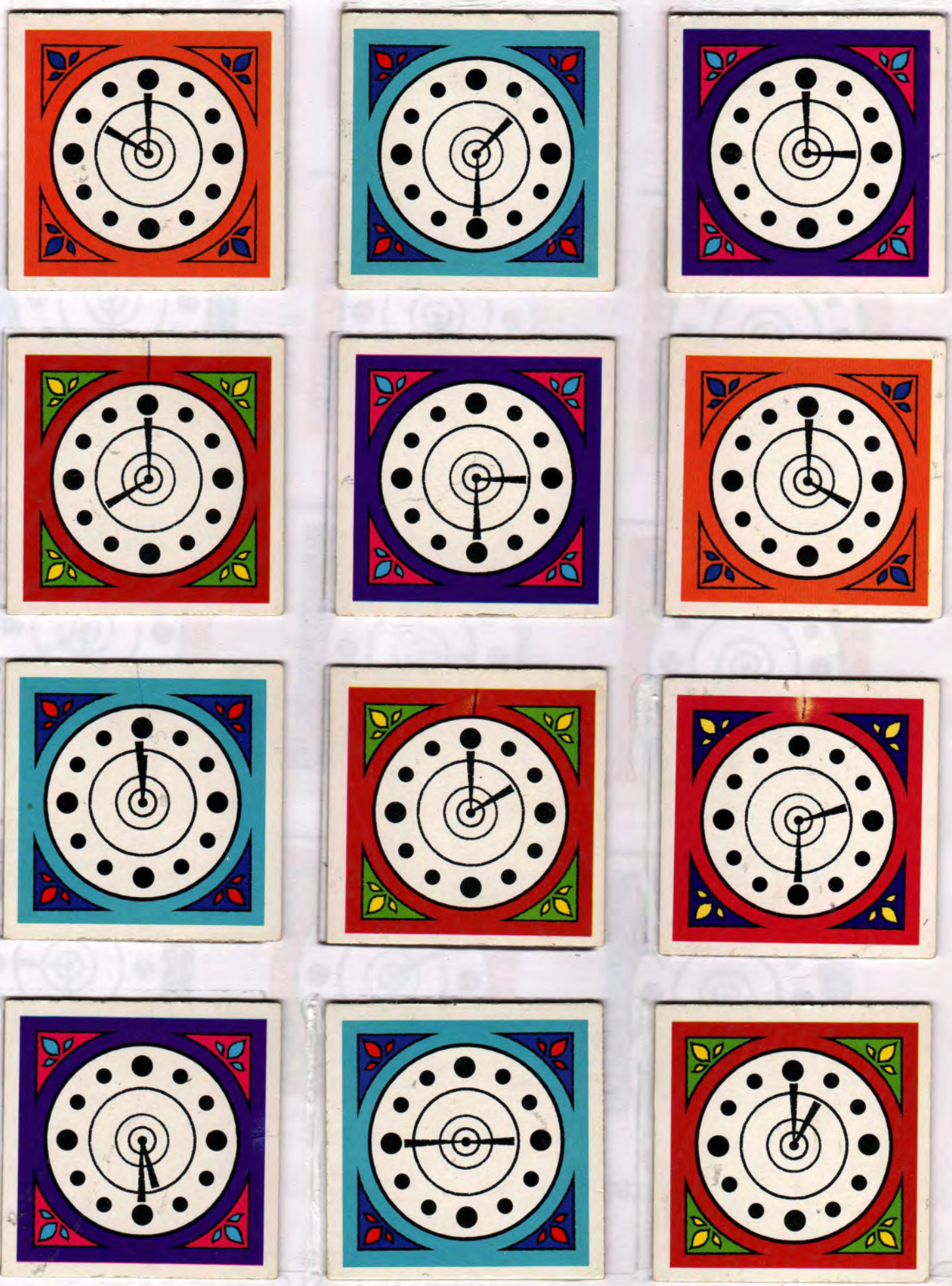

Welche Zeit zeigt die Uhr jeweils?

Gabriela Koperschmidt, Reinekestrasse 22, 27472 Cuxhaven,☎ 04721/39021

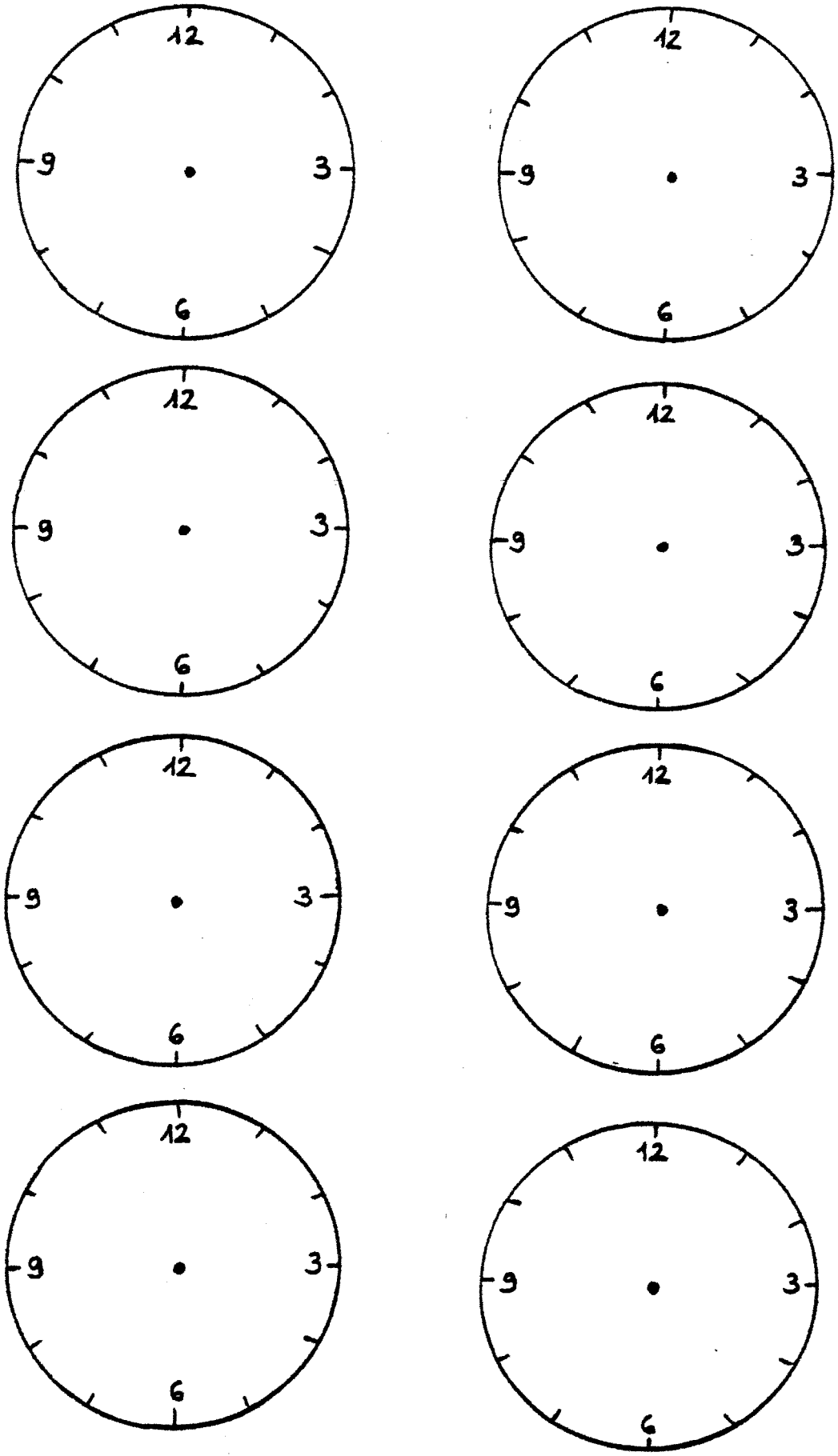

Kennst Du die Uhr?
Zeichne ein , wie spät es ist: 12 Uhr, 8 Uhr, 1 Uhr, 3 Uhr, 7 Uhr, 9 Uhr, 5 Uhr, 10 Uhr

Gabriela Koperschmidt, Reinekestrasse 22, 27472 Cuxhaven,☎ 04721/39021

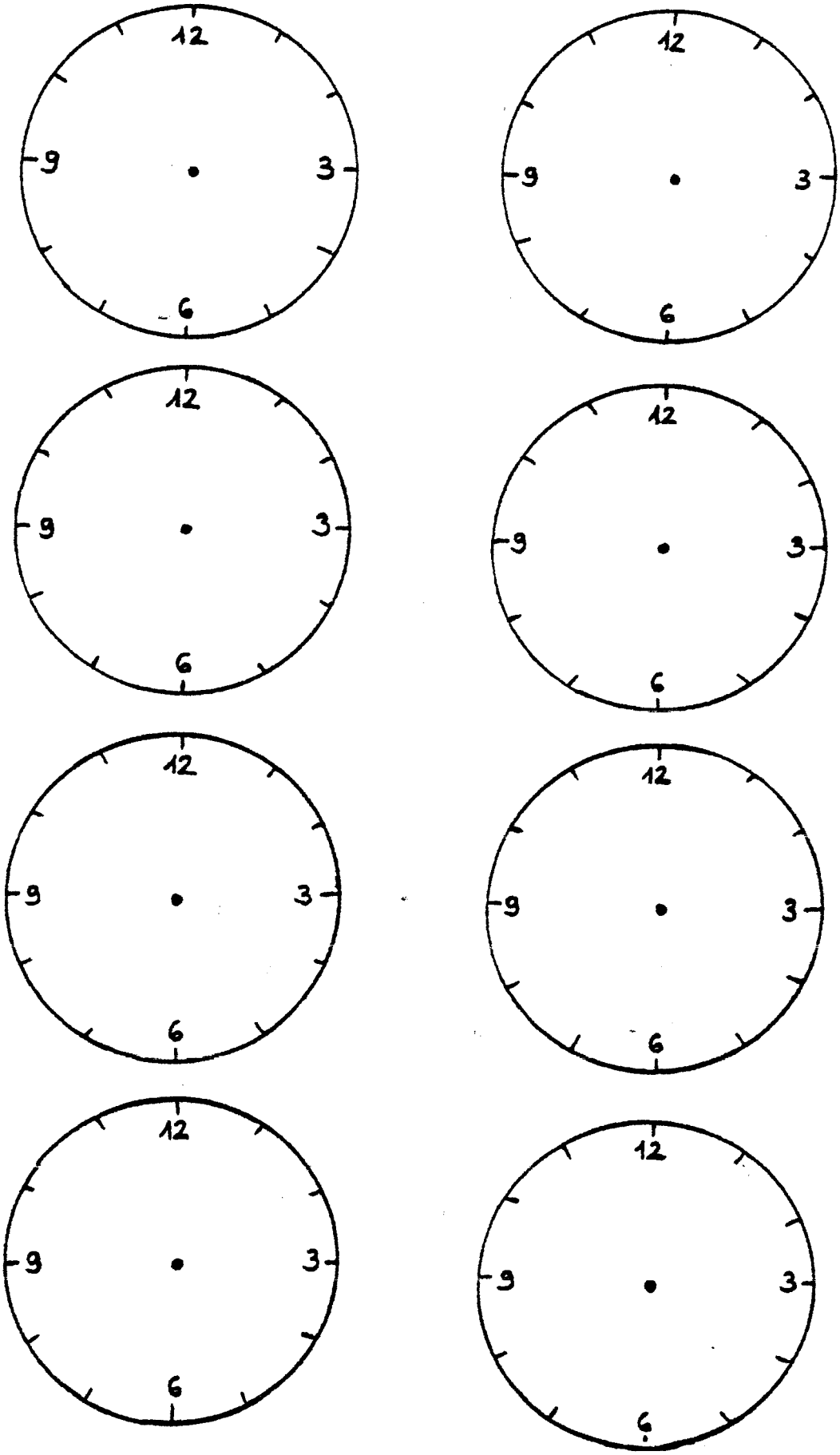

Kennst Du die Uhr?
Zeichne ein: Es ist: ½ 12 Uhr, ½ 8 Uhr, ½ 1 Uhr, ½ 3 Uhr, ½ 7 Uhr, ½ 9 Uhr, ½ 5 Uhr, ½ 10 Uhr.